© 2009 Terezinha Nunes

Maths session 7

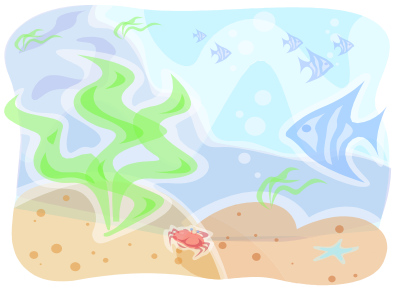

BK 7

Child's name: _____

Date: _____

School: _____

© 2009 Terezinha Nunes

Maths session 7

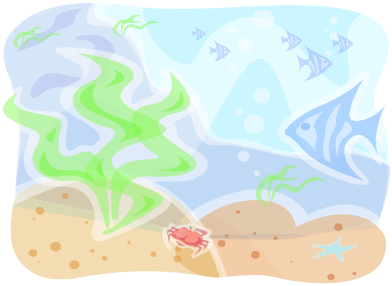

BK 7

Child's name: _____

Date: _____

School: _____

7A.	
7B.	
7C.	
7D.	
7E.	

7F.	

7A.	
7B.	
7C.	
7D.	
7E.	

7F.	

7G

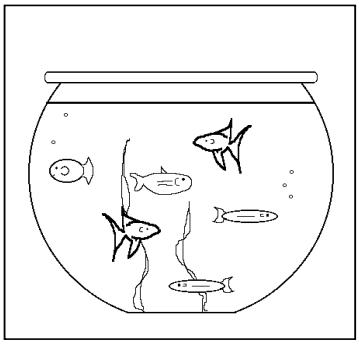

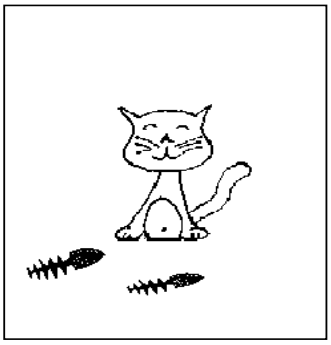

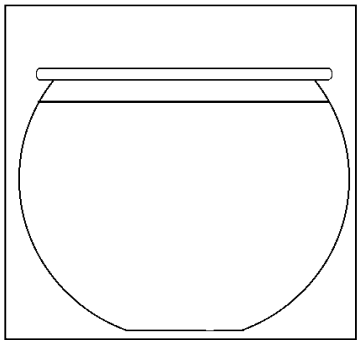

6 → -2 → ☐

7G

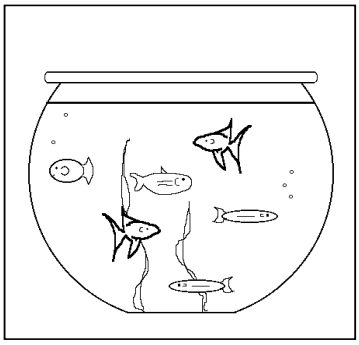

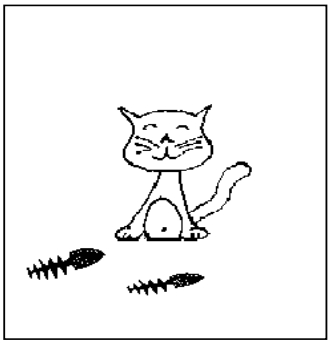

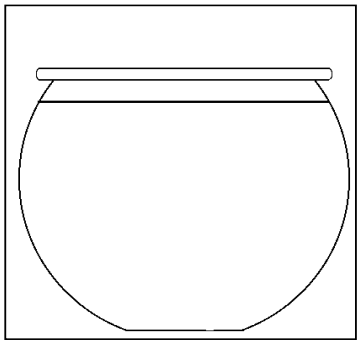

6 → -2 → ☐

7H

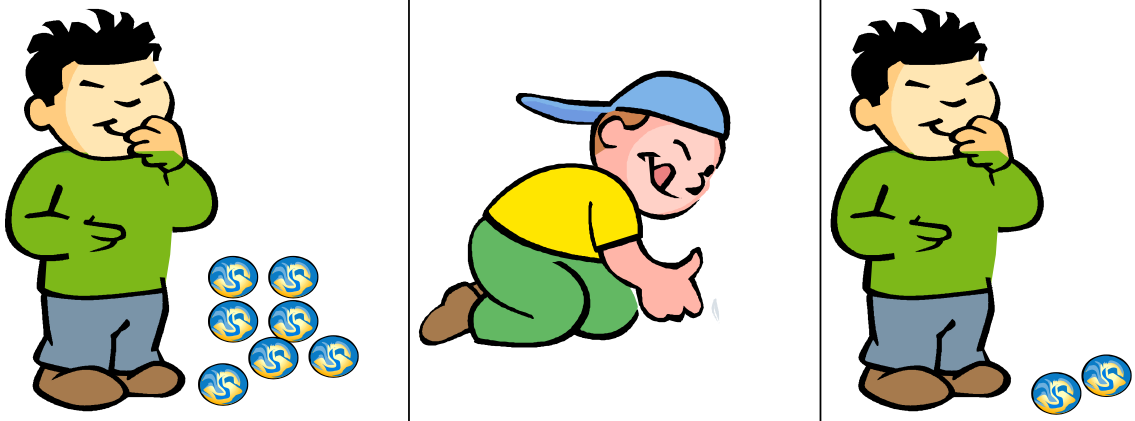

7 - 2

7H

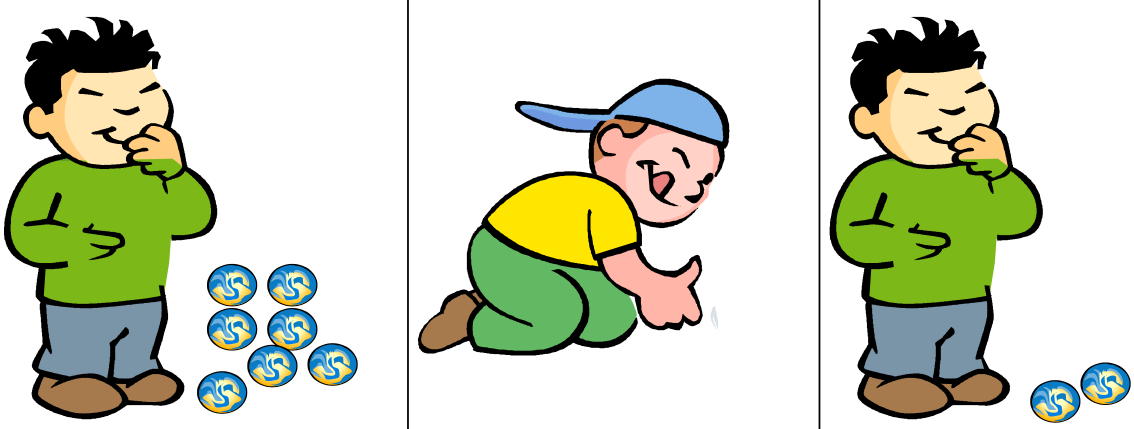

7 - 2

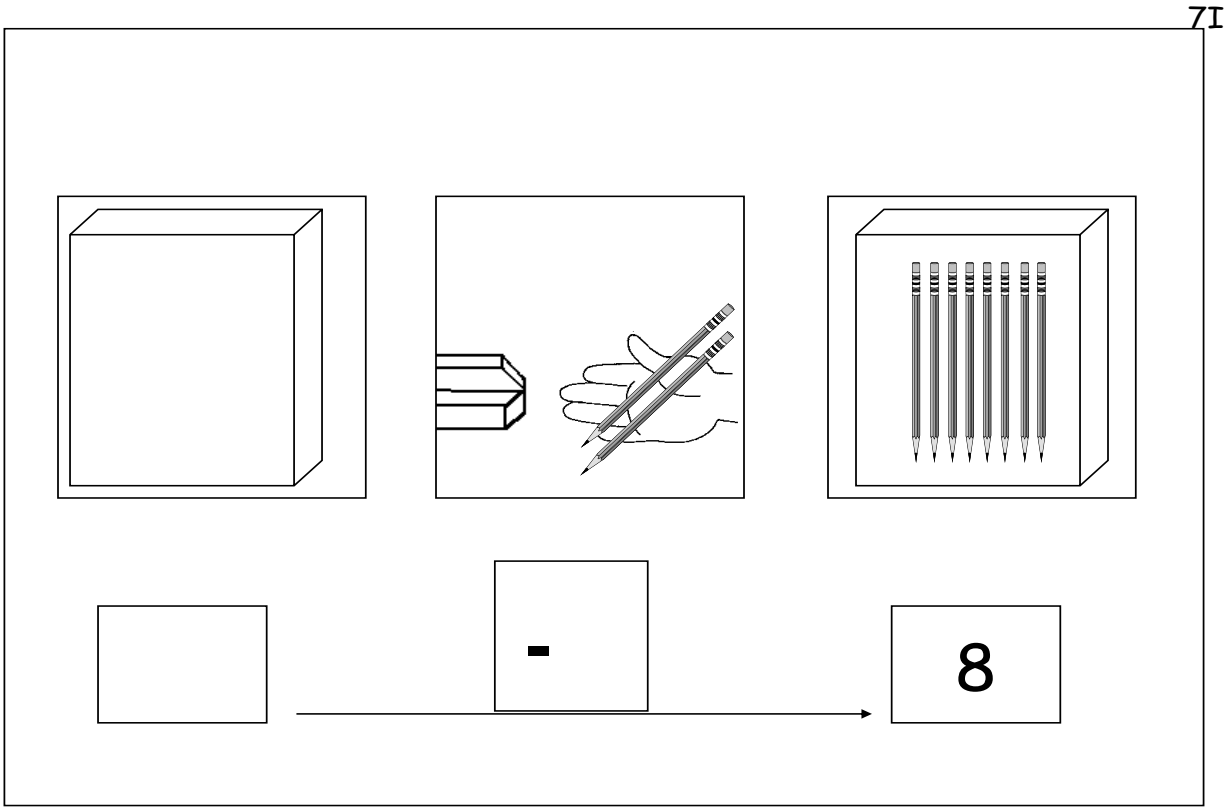

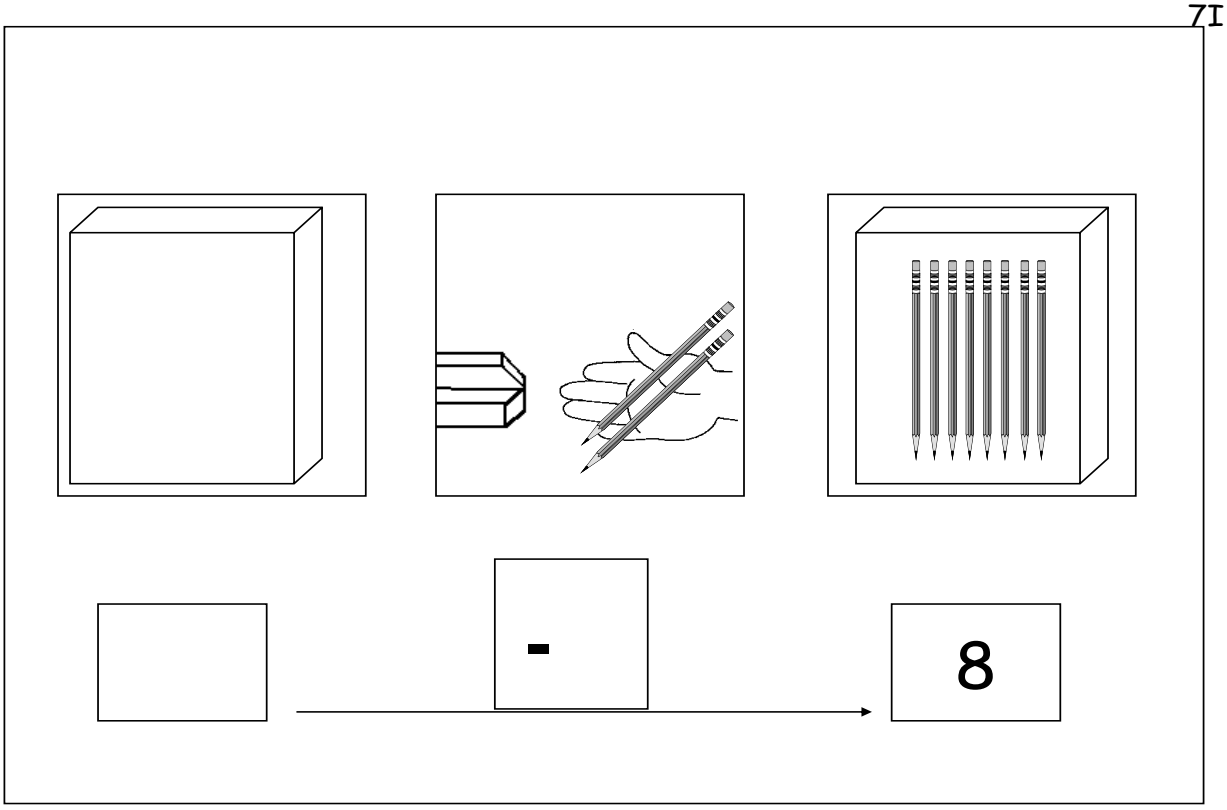

-
8

-
8

7J

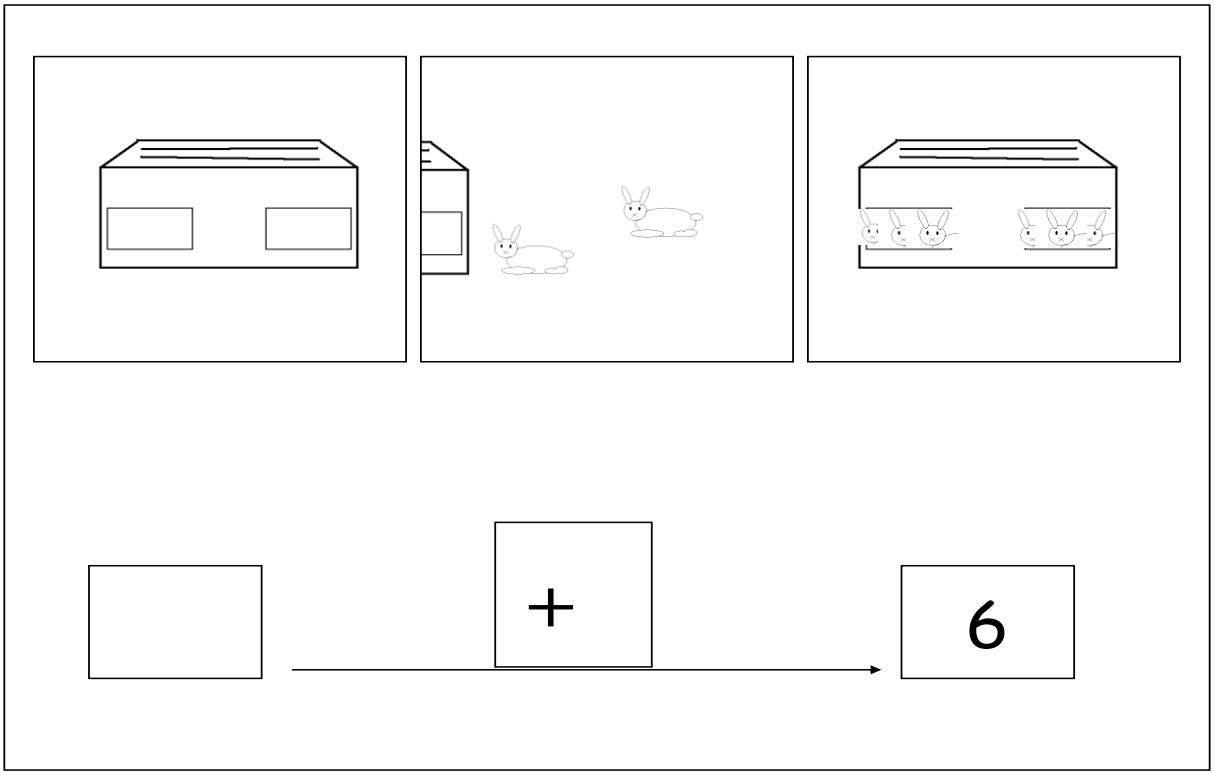

7J

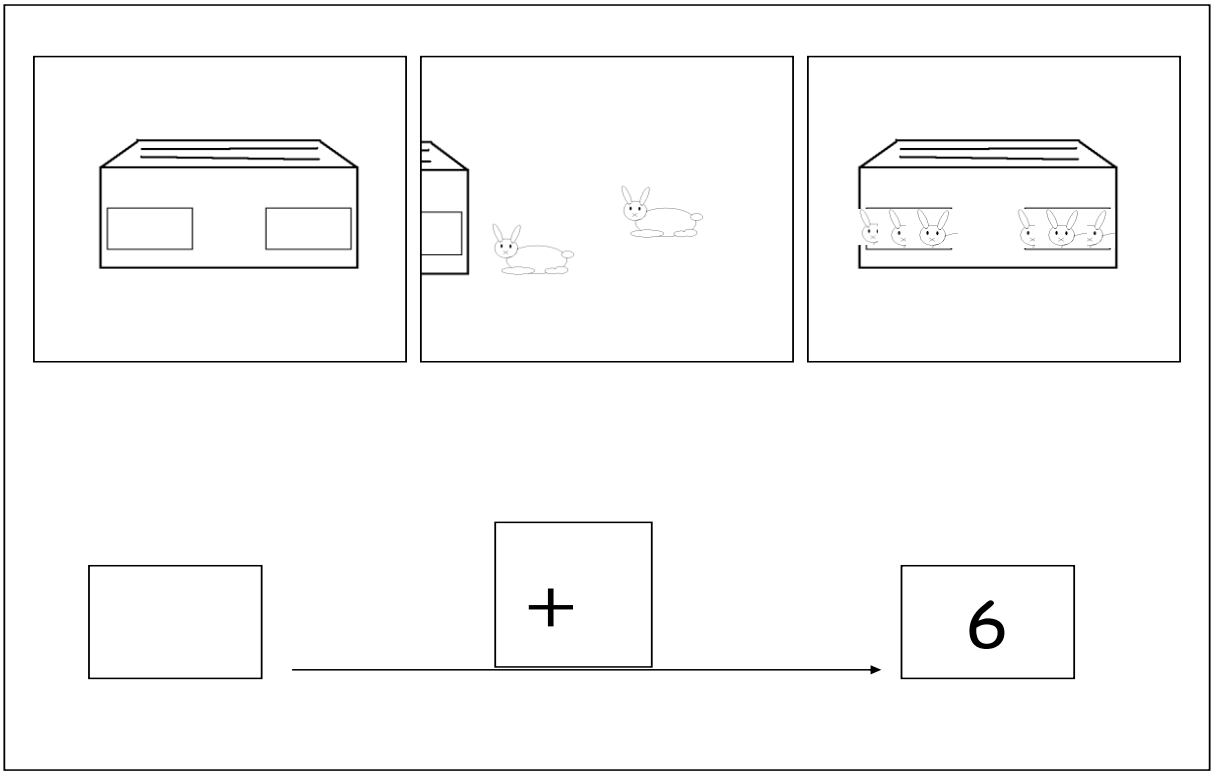

7K

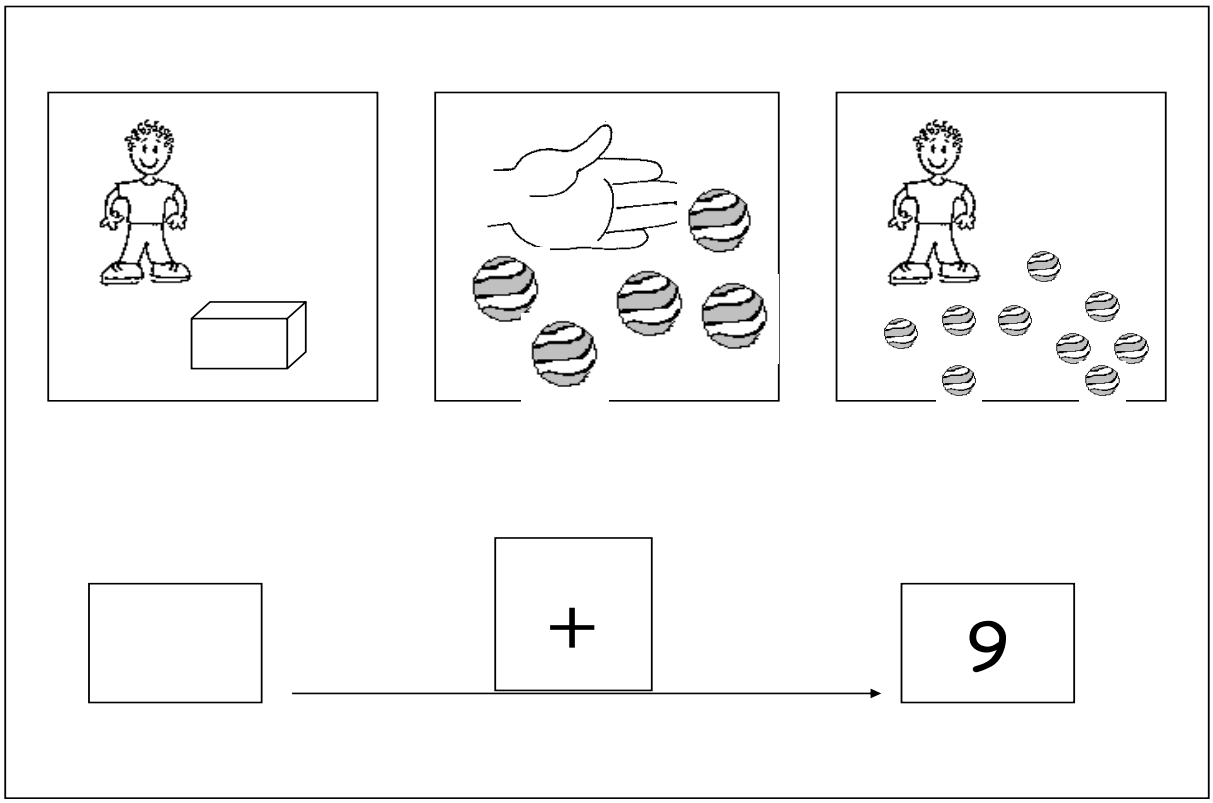

7K

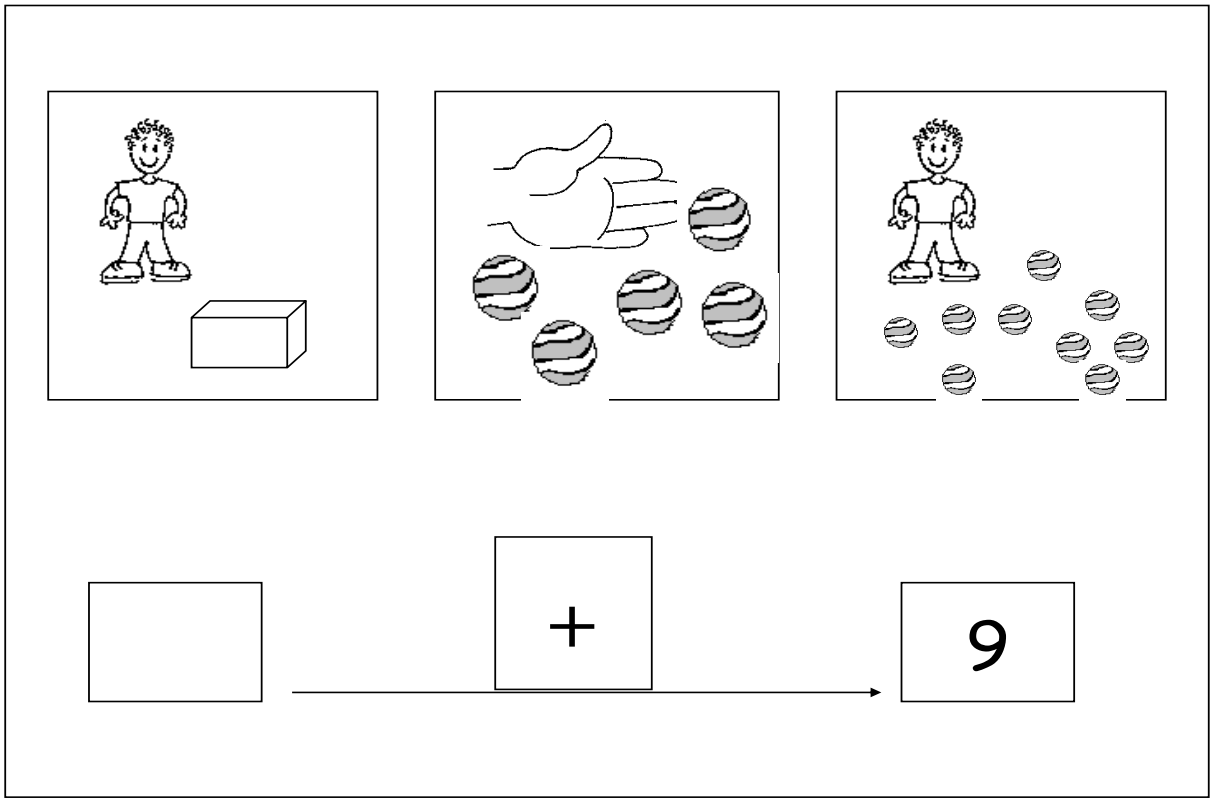

7L

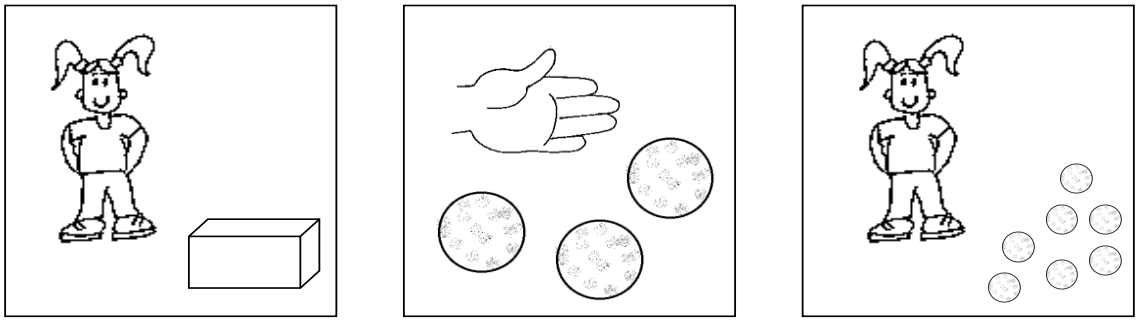

- 3

7

7L

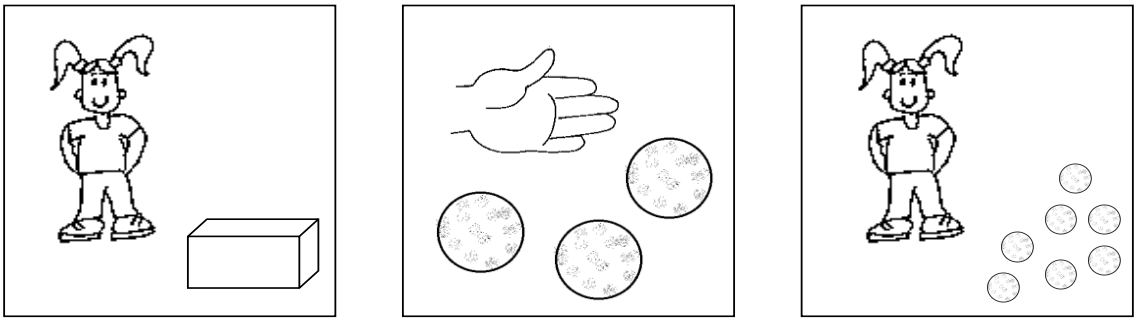

- 3

7

7M

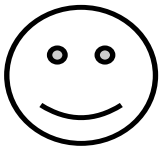

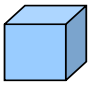

Your first answer

Biscuits altogether

7N

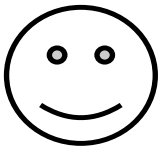

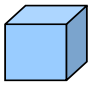

Your first answer

Biscuits altogether

7O

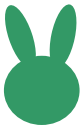

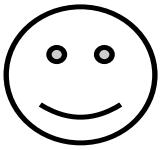

Your first answer

Rabbits each

7M

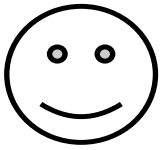

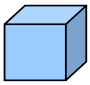

Your first answer

Biscuits altogether

7N

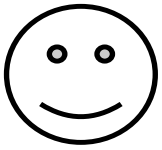

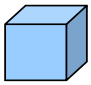

Your first answer

Biscuits altogether

7O

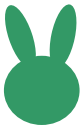

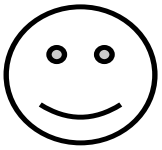

Your first answer

Rabbits each

7P

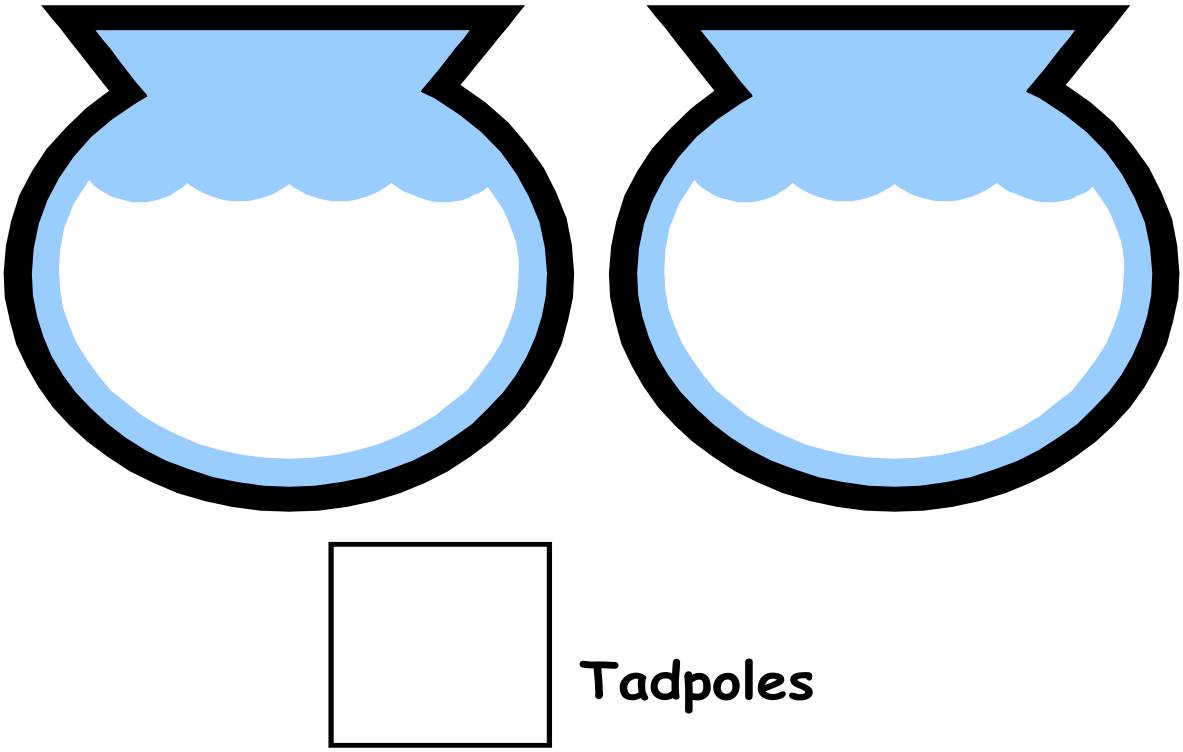

7P

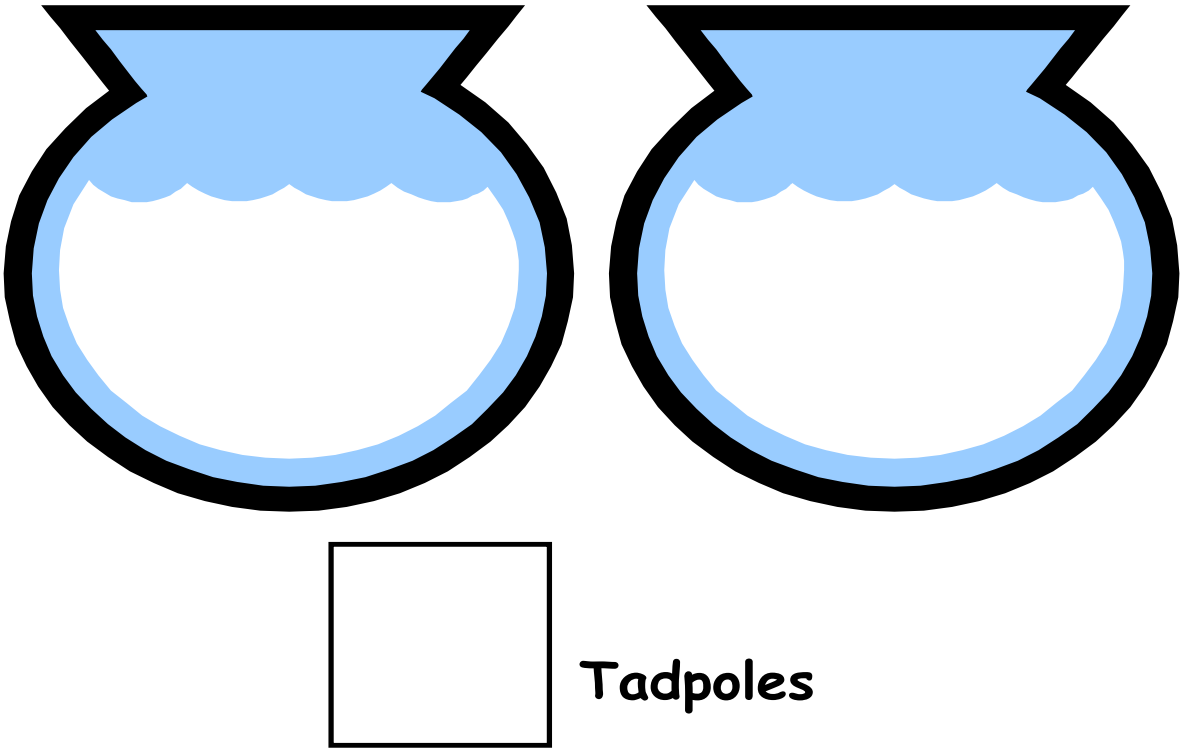

7Q

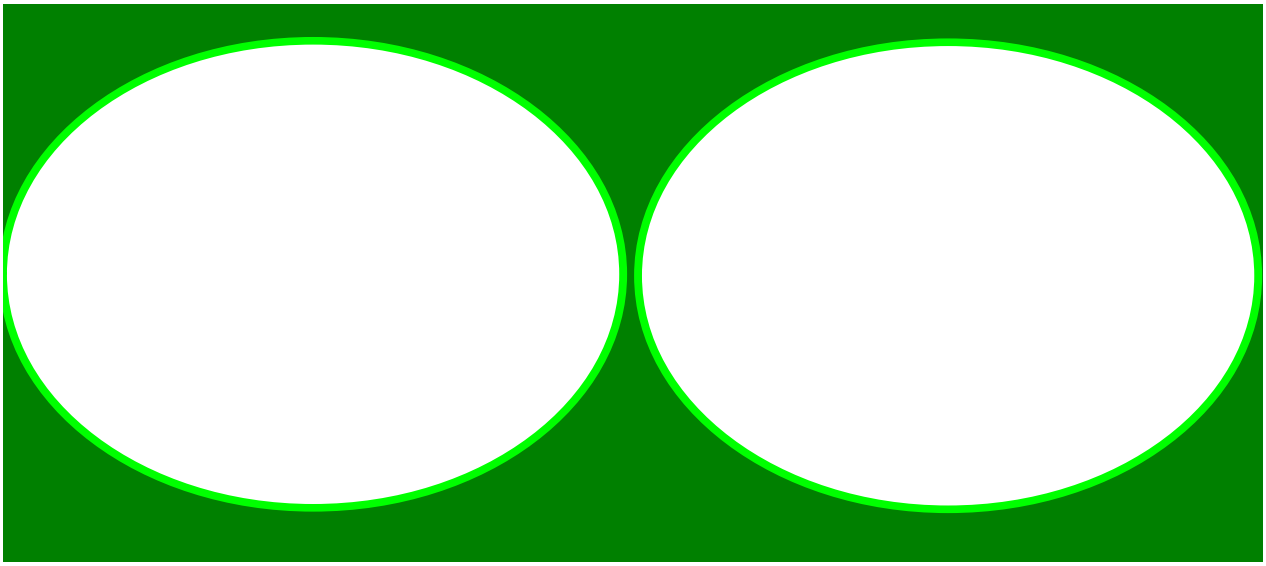

Walnuts

7Q

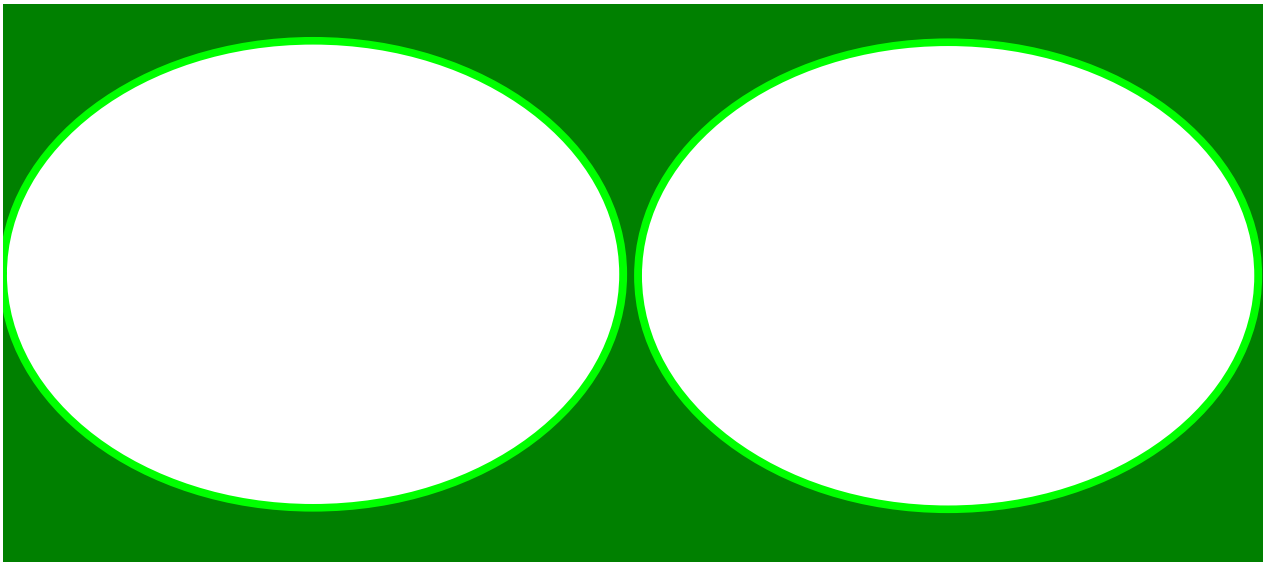

Walnuts

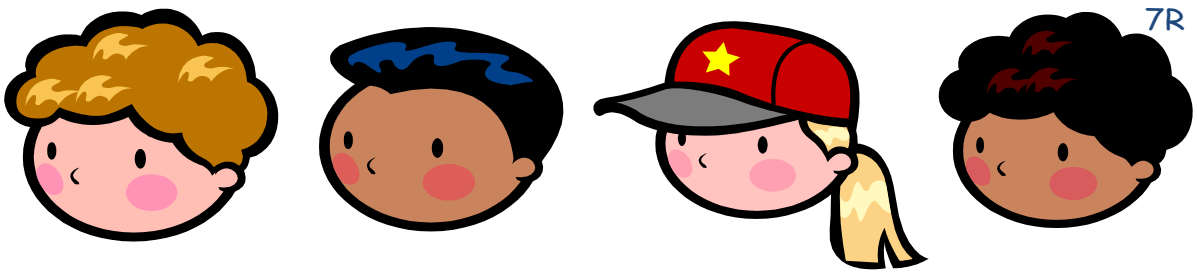

Cookies

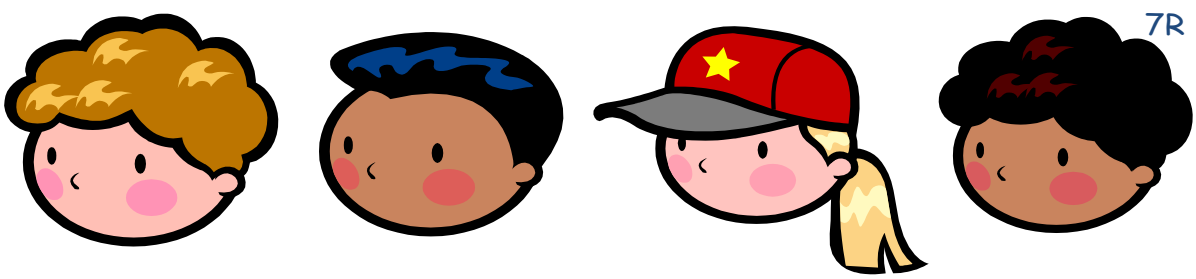

Cookies